BAL BHARATI PUBLIC SCHOOL, KHANDWA
HOLIDAY WORKSHEET

Important Instructions

1. The worksheets given below need to be done in respective subject notebooks to be done in math notebook .
2. All the worksheets will be discussed in the classroom, post winter break.
3. Encourage your ward to do the worksheets on his/ her own.

If required, please give parental assistance.

Name : _____ **Subject: Science** **Roll No. _____**

Class-IV **Date-** **Teacher's Sign: _____**

A .Take the correct answer

1. It is a term used when an animal sleeps for several months to protect itself from cold

A. Hibernation B. Respiration C. Extinction D. Digestion

2. The natural home of an animal is called its

A. House B. Nest C. Habitat D. Water

3. Monkeys are called

A. Terrestrial animals B. Aerial animals

C. Arboreal animals D. Aquatic animals

4. Carnivorous animals have well developed

A. Biting teeth B. Tearing animal C. Chewing animal D. Grinding teeth

5. Terrestrial animals breathe through

A. Air holes B. Gills C. Lunges D. Scales

6. Respiration in aquatic animals occurs by

A. Lungs B. Gills C. Ostrils D. Legs

7. Which is an aquatic adaptation?

A. Streamlined body B. Light and hollow bone C. Hair on body D. Gills

8. Bending of a stem towards sunlight is called

A. Geotropism B. Phototropism C. Hydrotropism D. Nasticism

9. Sunken stomata are present in

A. Hydrophytes B. Epiphytes C. Xerophytes D. Mesophytes

10. Animals that eat both plants and animals are called

A. Omnivorous B. Carnivorous C. Herbivores D. None of these

B. Write the T for true or F for false:-

1. A snake cross on its leg…….

2. Animal that live both in water and on land are called amphibians……..

3. Animal that spend most of that time on trees are called aquatic…….

4. A giraffe is an omnivore……..

5. Animal that live on or inside the body of other animals are called parasites……..

C. Think and answer

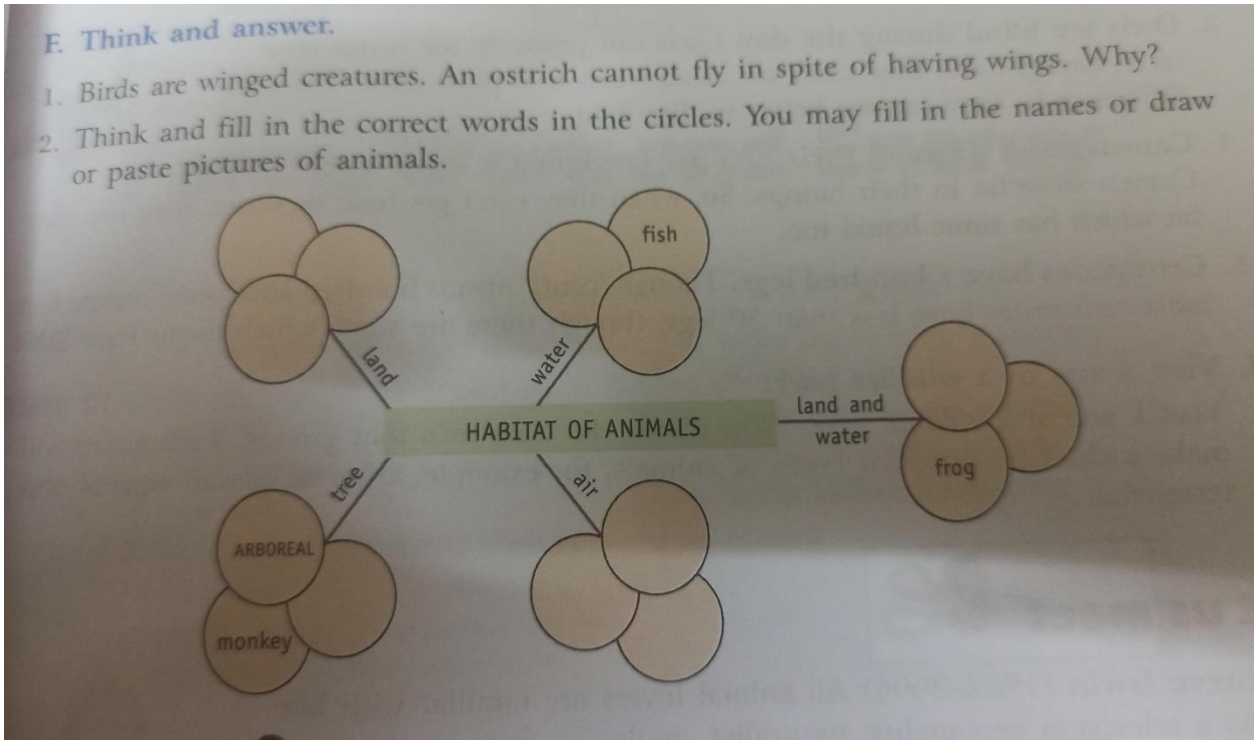

D. Answer these questions

1. Define adaptation
2. Differentiate between carnivore herbivore omnivore and parasites
3. Define aerial animals and arboreal animals with example.
4. Define aquatic animals and amphibians animals with two examples each
5. Define habitat.
6. Why do aerial animals have light bodies.
7. what are the different ways by which animal protect themselves.

BAL BHARATI PUBLIC SCHOOL, KHANDWA
HOLIDAY WORKSHEET

Name:_____ **Subject: English** **Roll No:_____**

Class-IV **Date-** **Teacher's Sign: _____**

Read the story carefully. Then find the bold words and underline the base word for each. Finally, answer the questions.

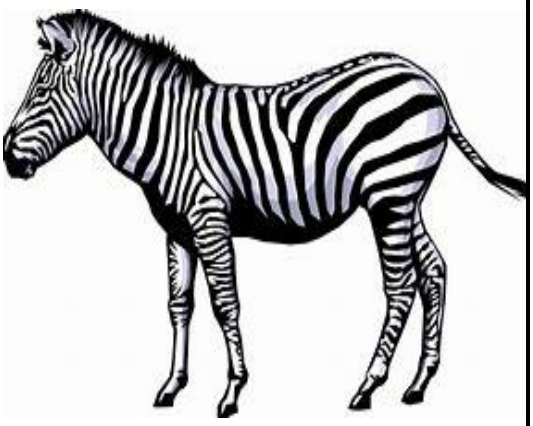

Zebras are among the most beautiful animals on earth. With their bold black-and-white stripes, they stand **apart** from other African animals. They roam **freely** over the large **African** plains. Many people don't know it, but the zebra is one of the few wild **horses** left in the world **today**. All horses belong to the same animal group, known as Equus.

Zebras are **shorter** than most other horses, their ears are **larger**, and some of them make a **barking** sound! Most importantly, only zebras have **stripes**-even their manes are striped! Many zebras have been killed for their beautiful skins. Fortunately, things are being done to protect zebras now. African governments and wildlife groups have set up nature preserves, where zebras can live without the risk of being hunted.

1. Where do all the world's wild zebras live?

……

……

2. What is the animal group to which zebras belong?

……

……

3. List three things you learned about zebras by reading the selection.

……

……

4. How are people trying to help protect zebras?

……

……

B. Fill in the comparative degree of adjective-

1. Radha is …….. than her sister. (tall / taller / tallest)
2. You are no …….. than him. (good / better / best)
3. This is the ……. movie I have watched. (good / better / best)
4. Iron is …… than gold. (hard / harder / hardest)
5. She is …… than me. (intelligent / more intelligent / most intelligent)
6. The parcel arrived …… than expected. (soon / sooner / soonest)

Type I: Use prefix in the below words to find out its opposite word.

1. Sense -
2. Happy-
3. Wrap-
4. Connect-
5. Comfortable-

Type II: Use the prefix or suffix to the given word provided in the bracket in its appropriate form.

1. You can't just believe it. The plot was _____ (believable)
2. I saw her just a few days ago, still, I miss her. It looks like she just _____ (appeared)
3. I am sorry, I didn't mean to hurt you. I must have _____ you. (Understood)
4. An_____(healthy) man leads a _____(pain) life.
5. He cracked the Civil Service Examination; he was _____ (success) for the second time.
6. Ria is _____ (child), she was crying a minute ago and suddenly she started laughing.

C. Write a letter to your friend asking him to go to Hanuwantiya water resort during winter vacation.

BAL BHARATI PUBLIC SCHOOL, KHANDWA
HOLIDAY WORKSHEET

Name:_____ **Subject: Hindi** **Roll No:_____**
Class-IV **Date-** **Teacher's Sign: _____**

★ नई आशाएं कार्यपत्रिका का पाठ 4, पाठ 5, तथा पाठ 6 जो पृष्ठ संख्या क्रमशः 9-10, 11-12, व 13-14 पर है। इन अध्यायों के सभी प्रश्नों के उत्तर लिखें–

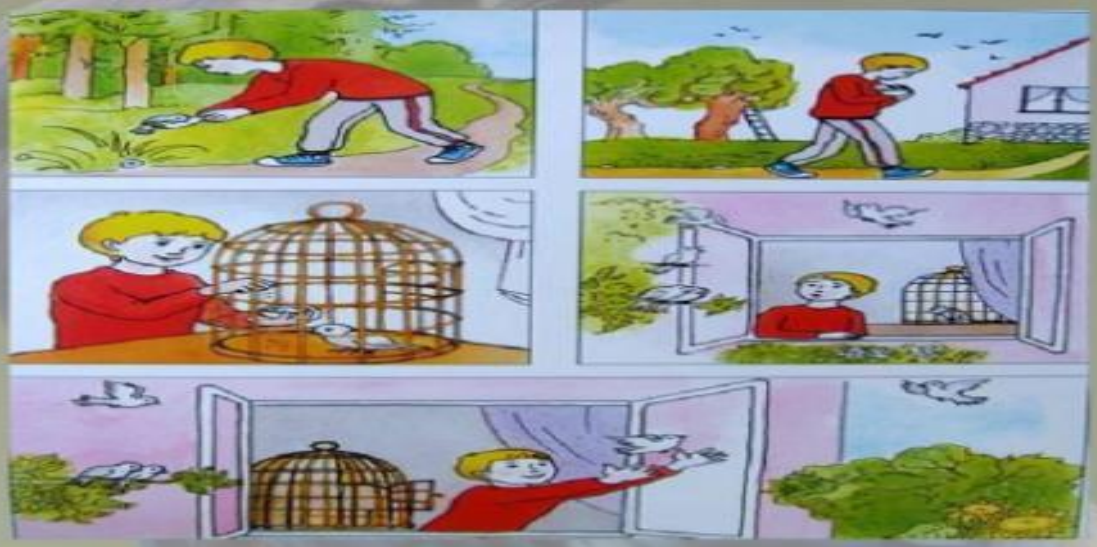

★ नीचे दिए गए चित्र को ध्यानपूर्वक देखें और दिए गए शब्दों की सहायता से कहानी पूर्ण करें–

कहानी लेखन

दी गई कहानी के चित्रों को देख और सही विकल्पो को चुन कर कहानी को पूरा करिये :

दवा	चिड़ियों	सैर	साथियों	चोट	चिड़िया
रमन	ठीक	पिंजरें	खाना और पानी		खोल

एक दिन रमन _____पर जा रहा था। उसे रास्ते में एक _____दिखी । चिड़िया को _____लगी थी । _____उस चिड़िया को अपने साथ घर ले आया । उस चिड़िया को उसने _____लगाई और एक _____में रख दिया । वह चिड़िया को समय से _____देता था । कुछ दिनों में चिड़िया _____हो गई । एक दिन रमन ने बहुत सी _____ को उड़ते हुए देखा । उसने अपनी चिड़िया का पिंजरा _____कर उसको भी उड़ा दिया ताकि वह अपने _____के साथ खुश रह सके ।

BAL BHARATI PUBLIC SCHOOL, KHANDWA
HOLIDAY WORKSHEET

Name: _____ Subject: Mathematics Roll No:_____

Class-IV Date - Teacher's Sign: _____

Q. Divide and also check the answer by multiplying:-

4869 ÷ 9

3255 ÷ 7

1924 ÷ 13

2904 ÷ 11

5928 ÷ 13

2112 ÷ 12

Q.1 Put '<', '>' or '=' sign:-

(a) 125 ÷ 5 ☐ 5 × 3 (b) 153 ÷ 3 ☐ 10 × 5 (c) 119 ÷ 7 ☐ 4 × 6

(d) 45 ÷ 9 ☐ 3 × 2 (e) 27 ÷ 3 ☐ 3 × 3 (f) 225 ÷ 5 ☐ 10 × 4

(g) 222 ÷ 3 ☐ 16 × 7 (h) 144 ÷ 6 ☐ 12 × 2 (i) 121 ÷ 11 ☐ 4 × 2

Q.2 Fill in the correct operations(=,-,× and ÷):-

(a) 75 ____ 50 = 25 (b) 70 ____ 5 = 14 (c) 16 ____ 8 = 128

(d) 325 ____ 25 = 300 (e) 27 ____ 9 = 243 (f) 256 ____ 8 = 56

(g) 234 ____ 123 = 357 (h) 753 ____ 3 = 245 (i) 415 ____ 85 = 500

(j) 95 ____ 9 = 855 (k) 188 ____ 4 = 752 (l) 225 ____ 15 = 15

(m) 475 ____ 456 = 931 (n) 340 ____ 10 = 3400 (o) 268 ____ 54 = 322

Q.3

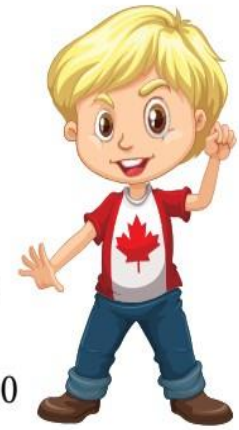

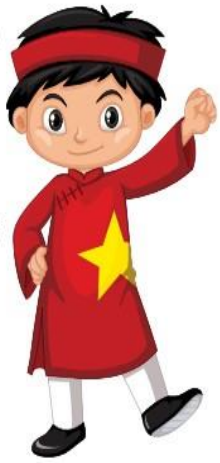

Fill in the blanks:-

(a) 256 ÷ 2 = _____ (b) _____ ÷ 100 = 256

(c) 25 × _____ = 75 (d) _____ × 12 = 144

(e) _____ ÷ 50 = 2500 (f) 150 ÷ _____ = 30

(g) 14 × _____ = 14000 (h) 123 ÷ 41 = _____

(i) 235000 ÷ _____ = 235 (j) 15 × 50 = _____

(k) 12 × 200 = _____ (l) _____ ÷ 10 = 64800

(m) 13500 ÷ _____ = 135 (n) _____ × 10 = 48400

(o) 132 × 20 = _____ (p) 143 × _____ = 143000

(q) _____ × 124 = 124 (r) _____ ÷ 100 = 1254

BAL BHARATI PUBLIC SCHOOL, KHANDWA
HOLIDAY WORKSHEET

Name:_____ Subject: Mathematics Roll No:_____

Class-IV Date- Teacher's Sign: _____

Q. Solve the following word problems on division:-

(a) Helena has 8 boxes of candies. Each box holds 23 candies. How many candies does Helen have?

(b) Mr. Sharma travelled 64000 metres. How many kilometres did he travel?

(c) Diana has 8 boxes of oranges. Each box holds 92 oranges. How many oranges does Diana have?

(d) During Christmas, about 336 planes take off every day from the airport. The airport opens 12 hours during each day at Christmas, how many planes take off from this airport in each hour?

(e) A stadium has 10,500 seats and it is divided into 12 equal sections. How many seats are there in each section?

(f) Jacqueline went to the store 91 times last month. She buys 8 bottle caps each time she goes to the store. How many bottle caps did Jacqueline buy last month?

(f) Douglas went to the store 3 times last month. He buys 32 peanuts each time he goes to the store. How many peanuts did Douglas buy last month?